Geometry – Mixed Triangles Worksheet

Name: _____ Hour: _____

Solve for the variables in each example. (You will solve these problems using a variety of methods)

1.

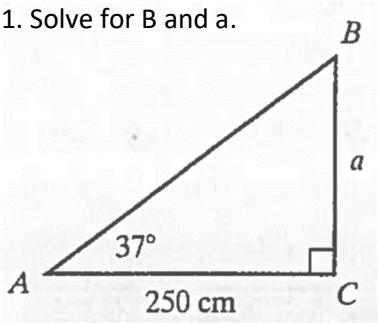

Solve for B and a.

2.

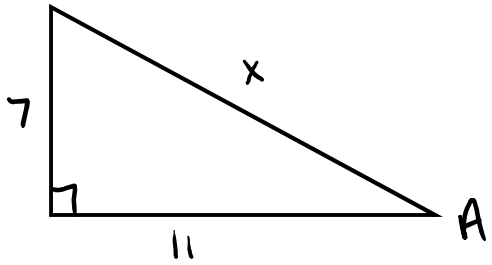

Solve for x and A.

3.

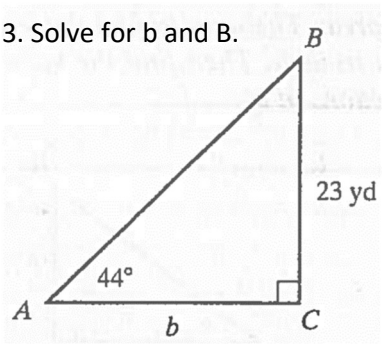

Solve for b and B.

4.

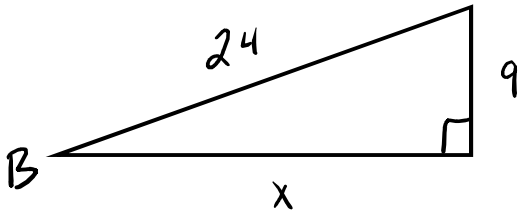

Solve for x and B.

5.

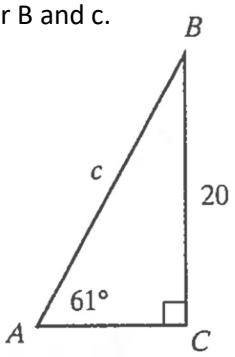

Solve for B and c.

6.

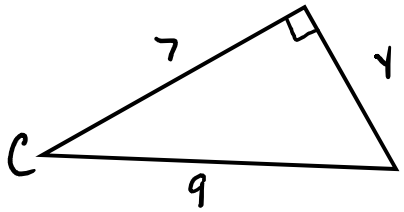

Solve for y and C

7.

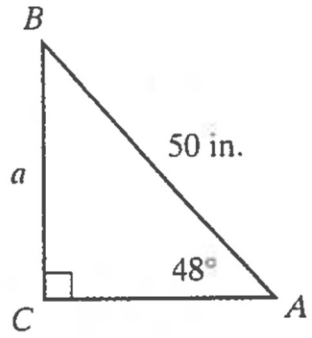

Solve for B and a.

8.

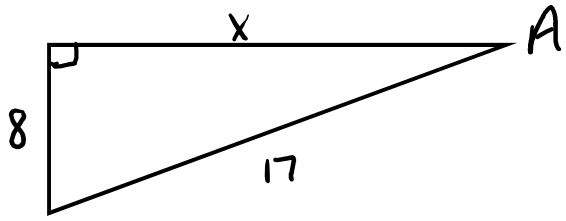

Solve for x and A.

9.

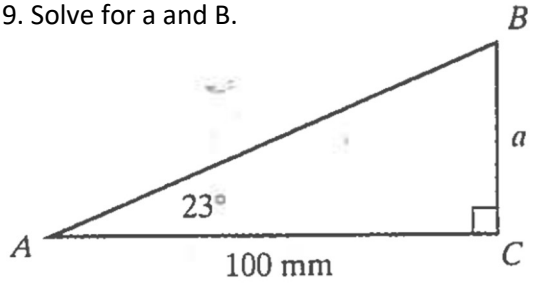

Solve for a and B.

10.

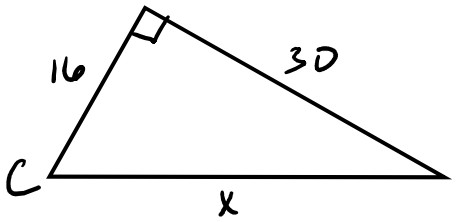

Solve for x and C.